Math zone 4 kids
mathzone4kids.com

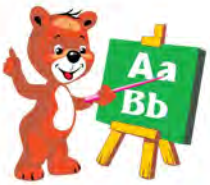

Name _____
Date _____

Write the fraction

1.

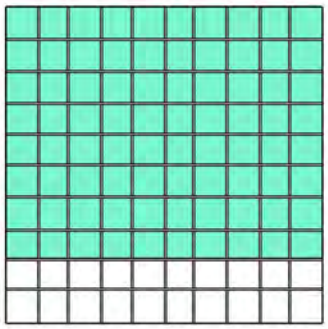

$= \frac{80}{100}$

2.

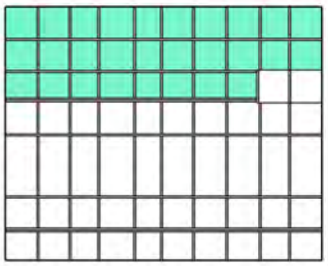

=

3.

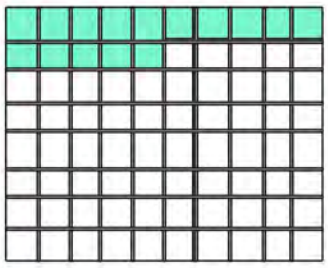

=

4.

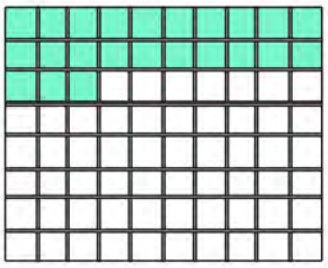

=

5.

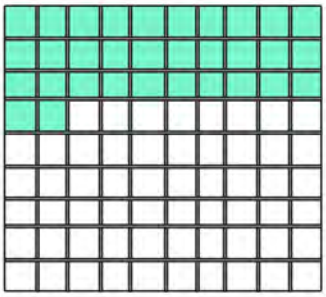

=

Grade