Name: Date:

Class: Teacher:

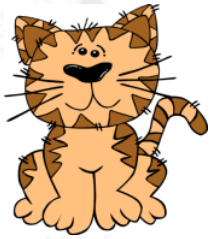

# Time

Show the time for each clock.

1. 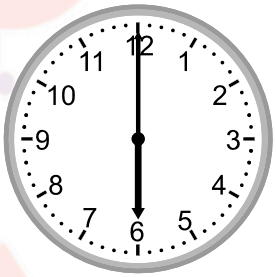

2. 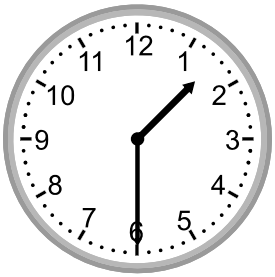

3. 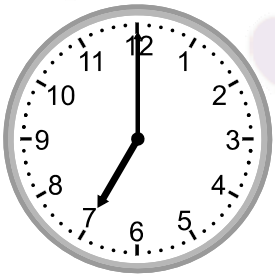

4. 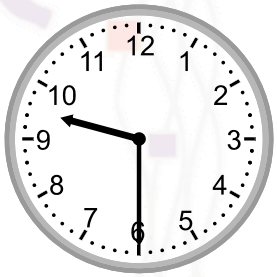

5. 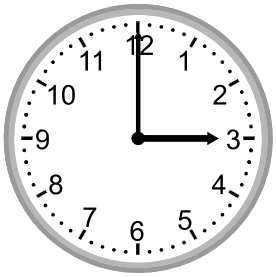

6. 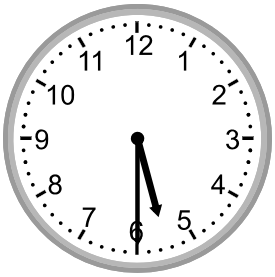

7. 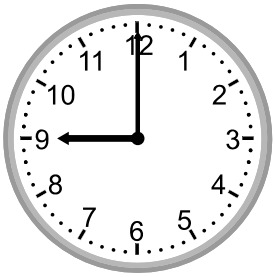

8. 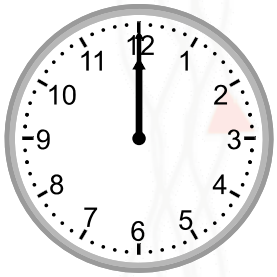

9. 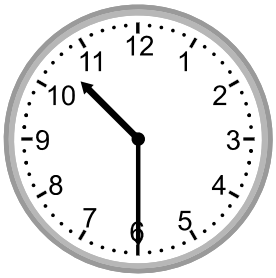

10. 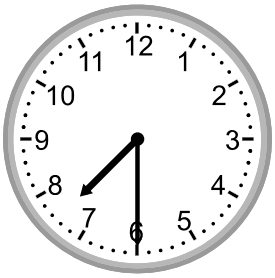

11. 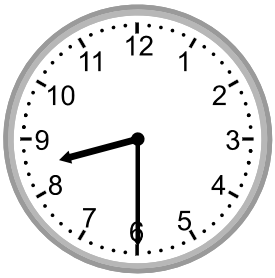

12. 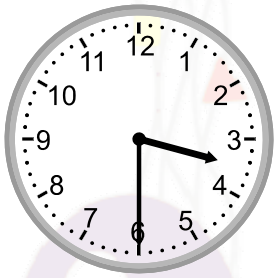

13. 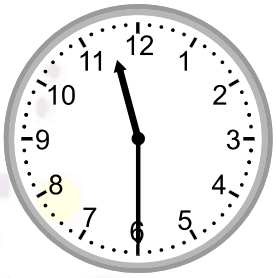

14. 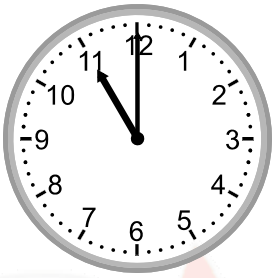

15. 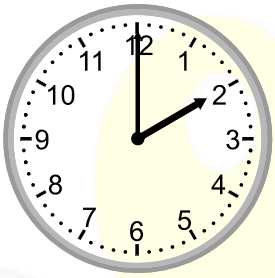

16. 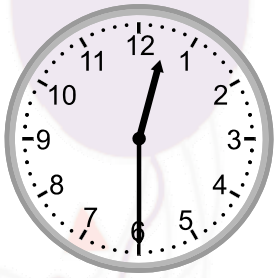

© www.math4champions.com

Name: Date:

Class: Teacher:

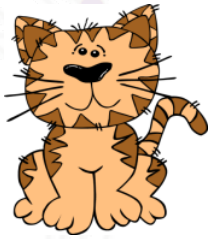

# Time

Show the time for each clock.

1. 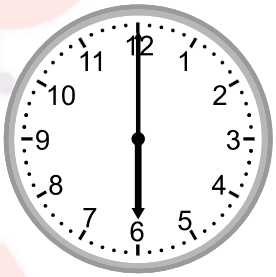

6:00

2. 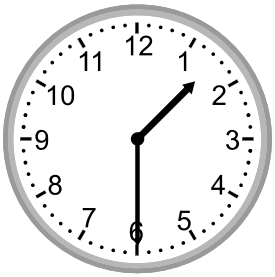

1:30

3. 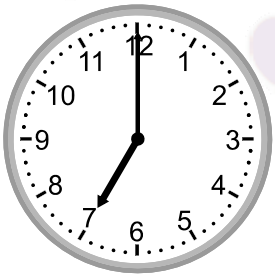

7:00

4. 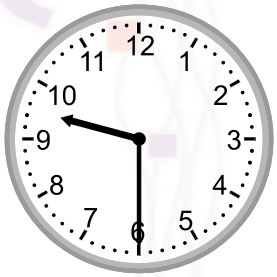

9:30

5. 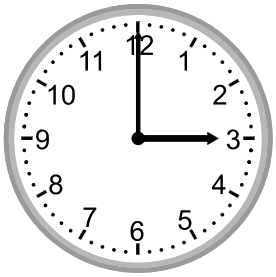

3:00

6. 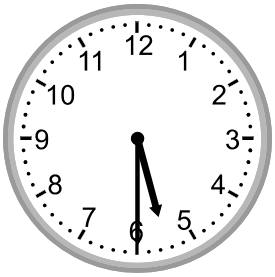

5:30

7. 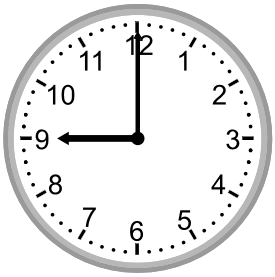

9:00

8. 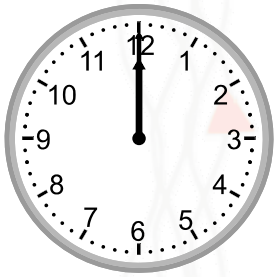

12:00

9. 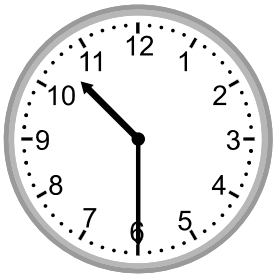

10:30

10. 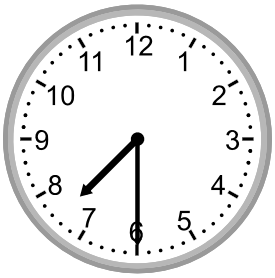

7:30

11. 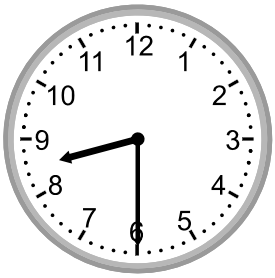

8:30

12. 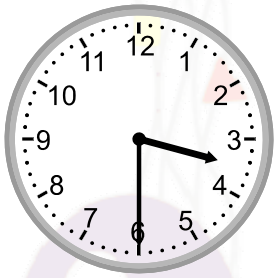

3:30

13. 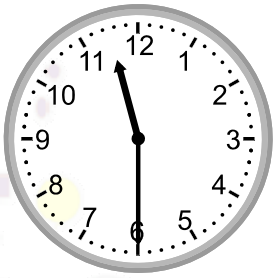

11:30

14. 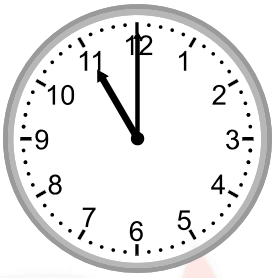

11:00

15. 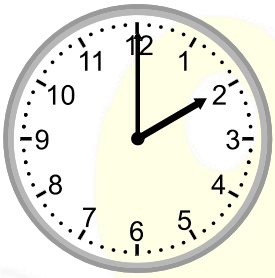

2:00

16. 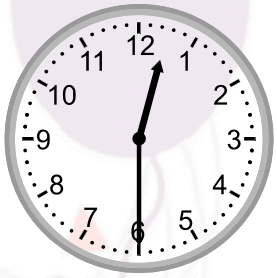

12:30

© www.math4champions.com