Name: Date:

Class: Teacher:

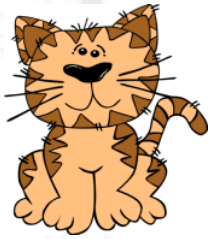

Time

Show the time for each clock.

1. 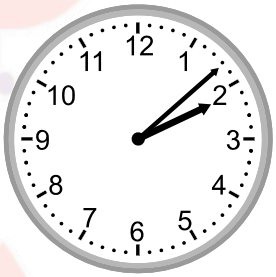

2. 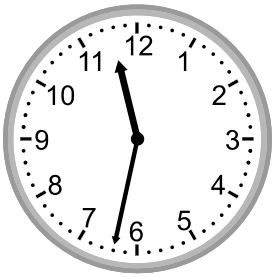

3. 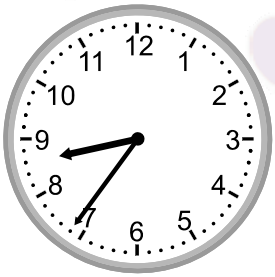

4. 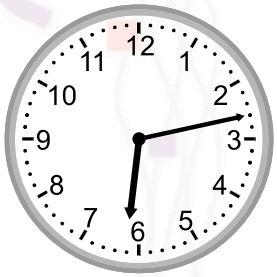

5. 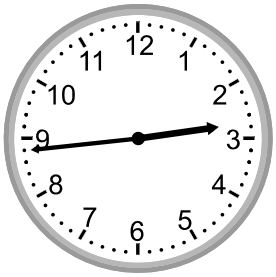

6. 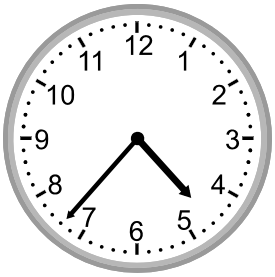

7. 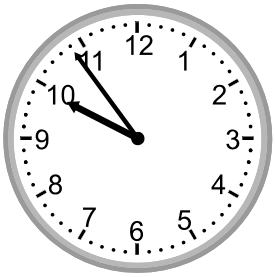

8. 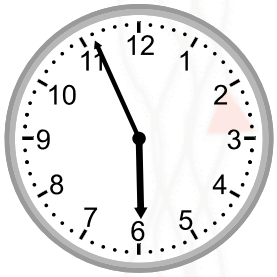

9. 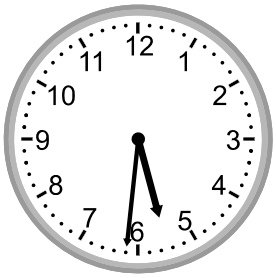

10. 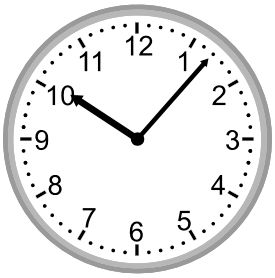

11. 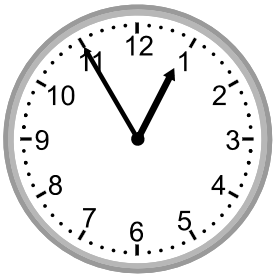

12. 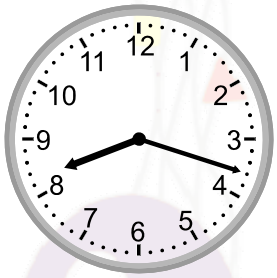

13. 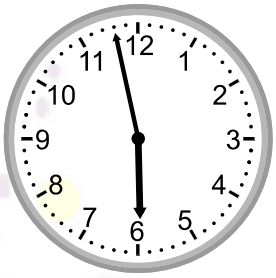

14. 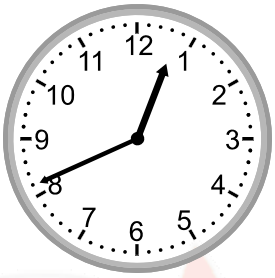

15. 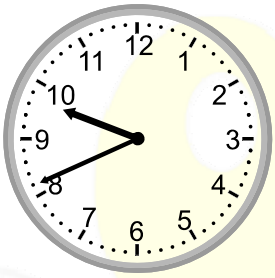

16. 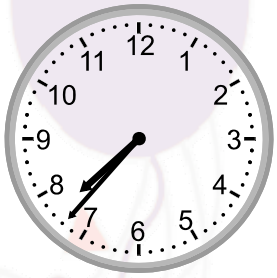

© www.math4champions.com

Name: Date:

Class: Teacher:

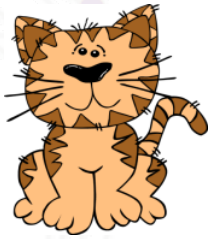

Time

Show the time for each clock.

1. 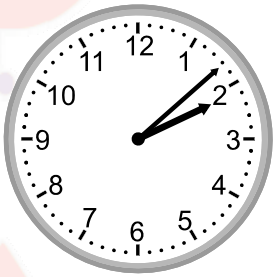

2:08

2. 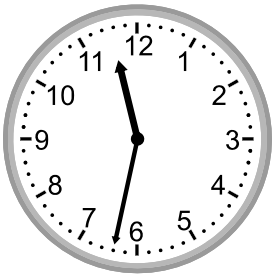

11:32

3. 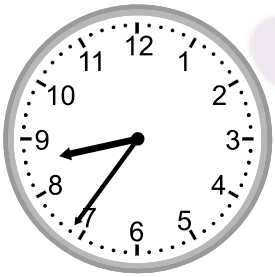

8:36

4. 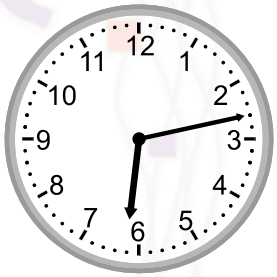

6:13

5. 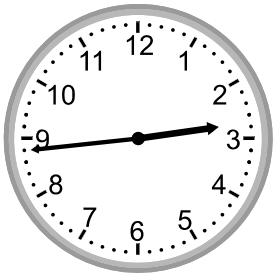

2:44

6. 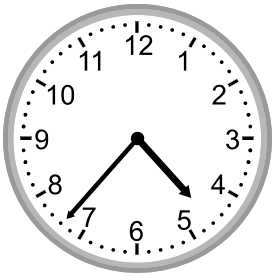

4:37

7. 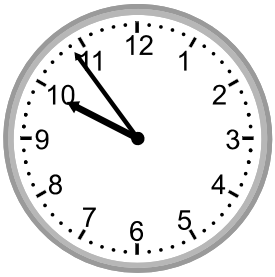

9:54

8. 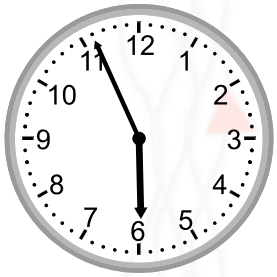

5:56

9. 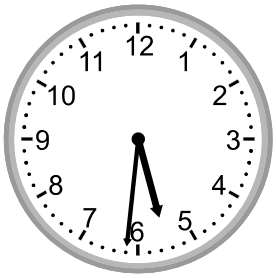

5:31

10. 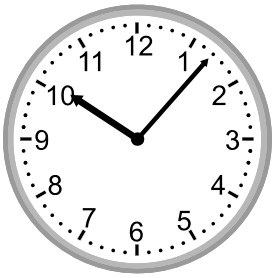

10:07

11. 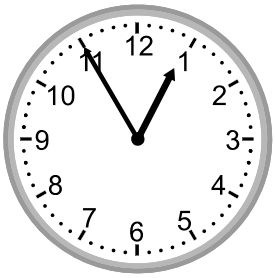

12:55

12. 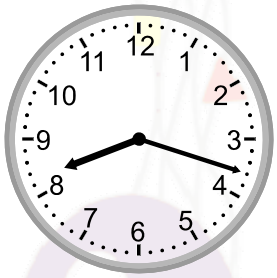

8:18

13. 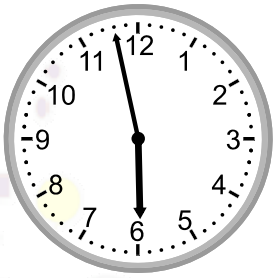

5:58

14. 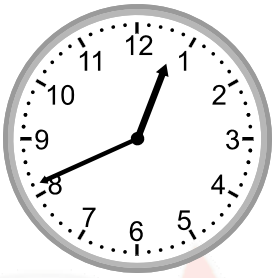

12:41

15. 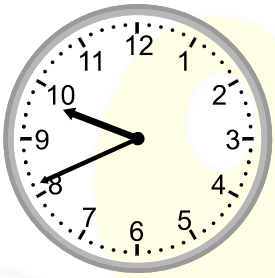

9:41

16. 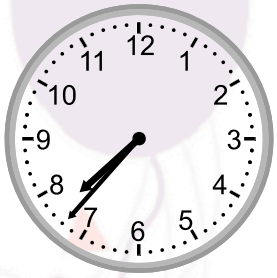

7:37

© www.math4champions.com